Reading a Bar Graph Name:

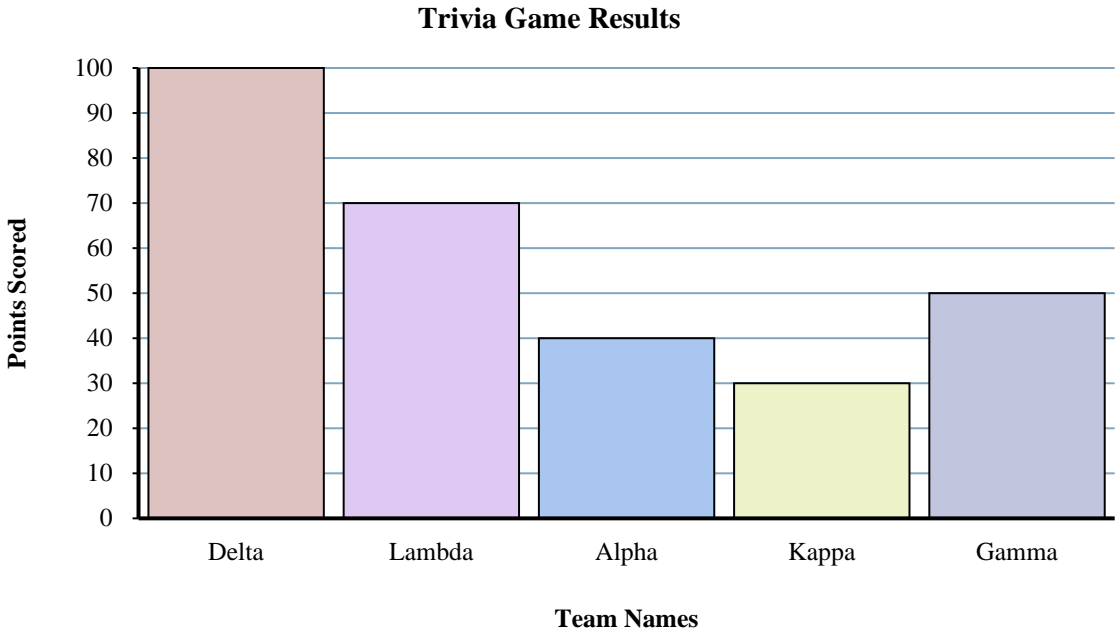

At the 'Brain Drain' championships teams earned points for answering trivia questions. Their final scores are shown below. Use the graph to answer the questions.

1) Which team scored the most points?

2) Which team scored the fewest points?

3) Did team Alpha or team Gamma score fewer points?

4) What is the total number of points earned in the game?

5) Did team Kappa or team Alpha score more points?

6) How many points did team Kappa score?

7) What is the combined points scored by Delta and Alpha?

8) How many fewer points did team Lambda score than team Delta?

9) Which team scored 70 points?

10) What is the difference in the number of points Delta scored and the number Gamma scored?

Answers

1. _____
2. _____
3. _____
4. _____
5. _____
6. _____
7. _____
8. _____
9. _____
10. _____

1-10	90	80	70	60	50	40	30	20	10	0

Reading a Bar Graph

Name: **Answer Key**

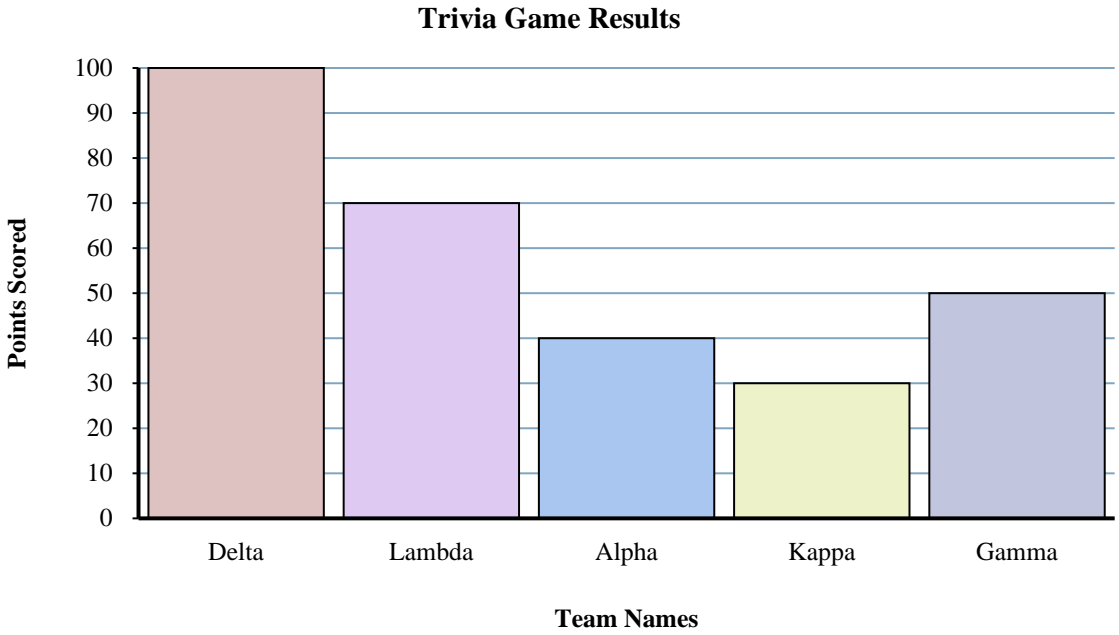

At the 'Brain Drain' championships teams earned points for answering trivia questions. Their final scores are shown below. Use the graph to answer the questions.

1) Which team scored the most points?

2) Which team scored the fewest points?

3) Did team Alpha or team Gamma score fewer points?

4) What is the total number of points earned in the game?

5) Did team Kappa or team Alpha score more points?

6) How many points did team Kappa score?

7) What is the combined points scored by Delta and Alpha?

8) How many fewer points did team Lambda score than team Delta?

9) Which team scored 70 points?

10) What is the difference in the number of points Delta scored and the number Gamma scored?

Answers

1. **Delta**
2. **Kappa**
3. **Alpha**
4. **290**
5. **Alpha**
6. **30**
7. **140**
8. **30**
9. **Lambda**
10. **50**

1-10	90	80	70	60	50	40	30	20	10	0